Les angles droits

Fiche n°3

Prénom : date :

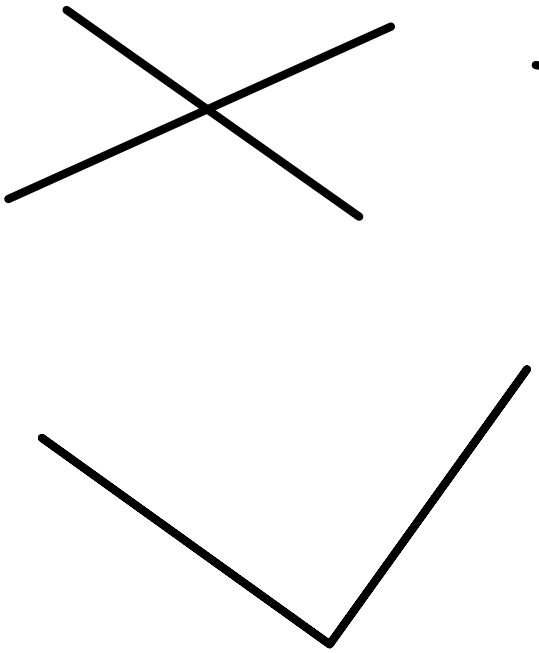

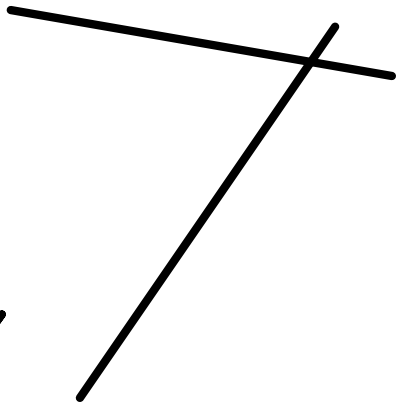

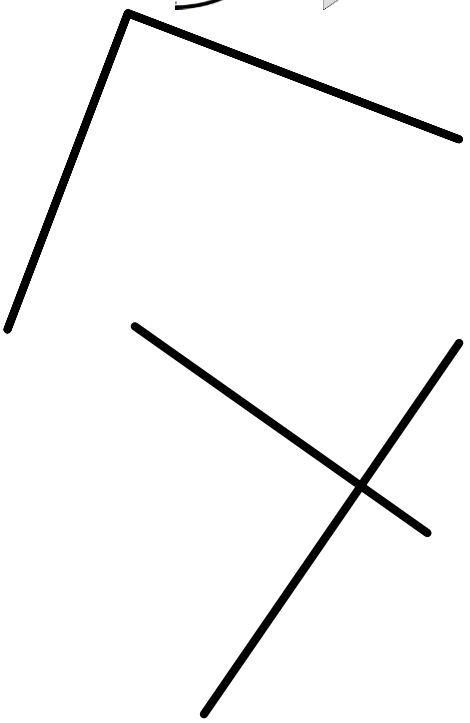

Consigne: Marque les angles droits d'un petit symbole rouge. Utilise un gabarit ou une équerre.

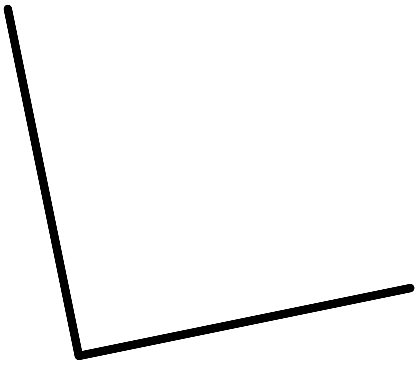

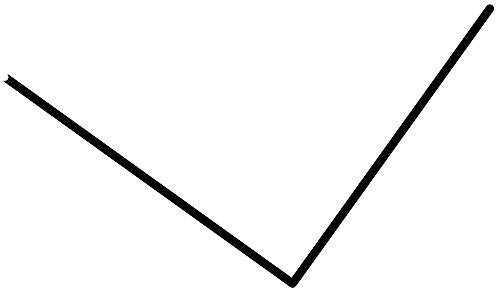

Consigne: Termine les polygones en respectant le nombres d'angles droits et de côtés demandés. Utilise ton équerre.

Je suis un polygone à 5 côtés et 2 angles droits.

Je suis un polygone à 4 côtés et 4 angles droits.

Les angles droits

Fiche n°3

Correction

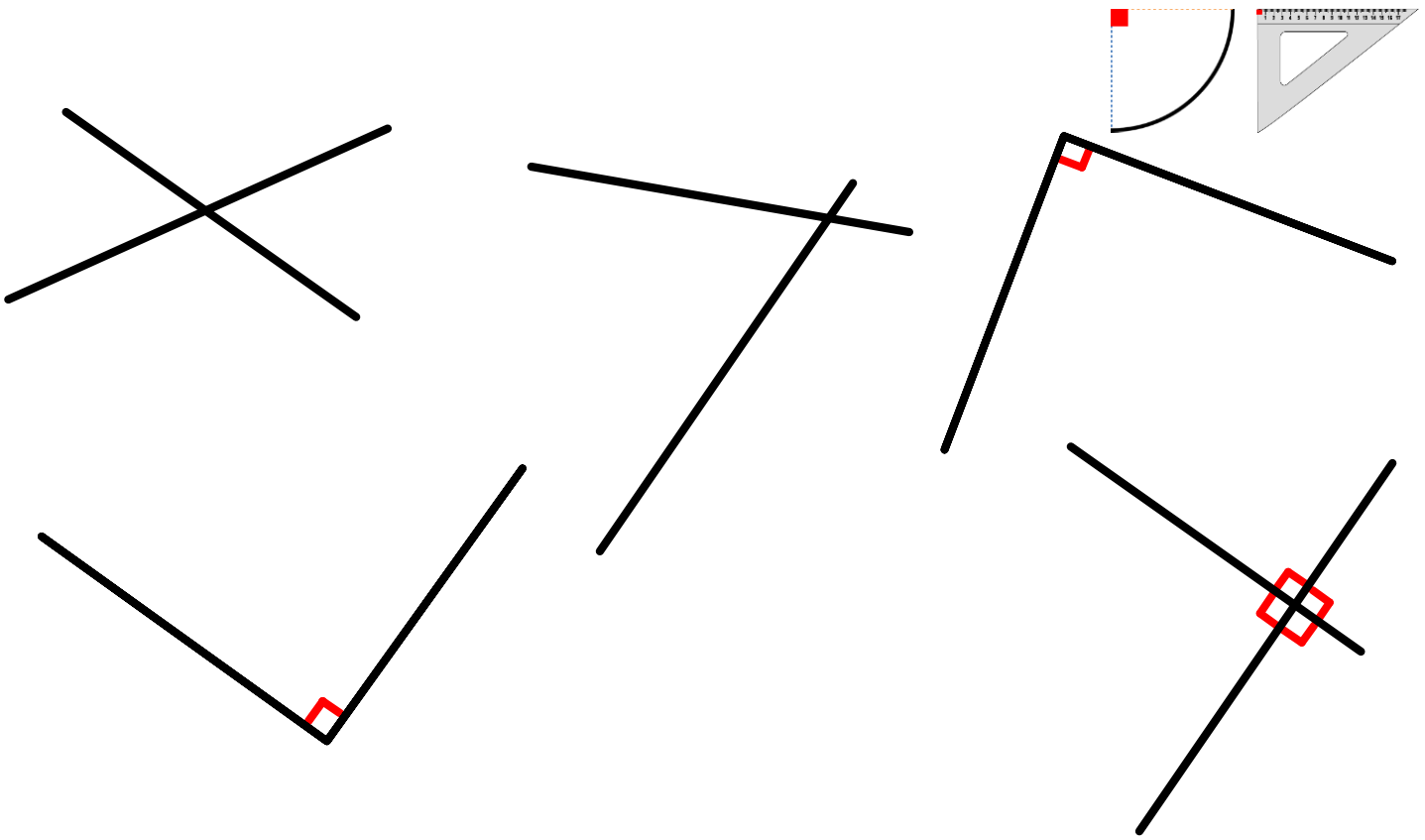

Consigne: Marque les angles droits d'un petit symbole rouge. Utilise un gabarit ou une équerre.

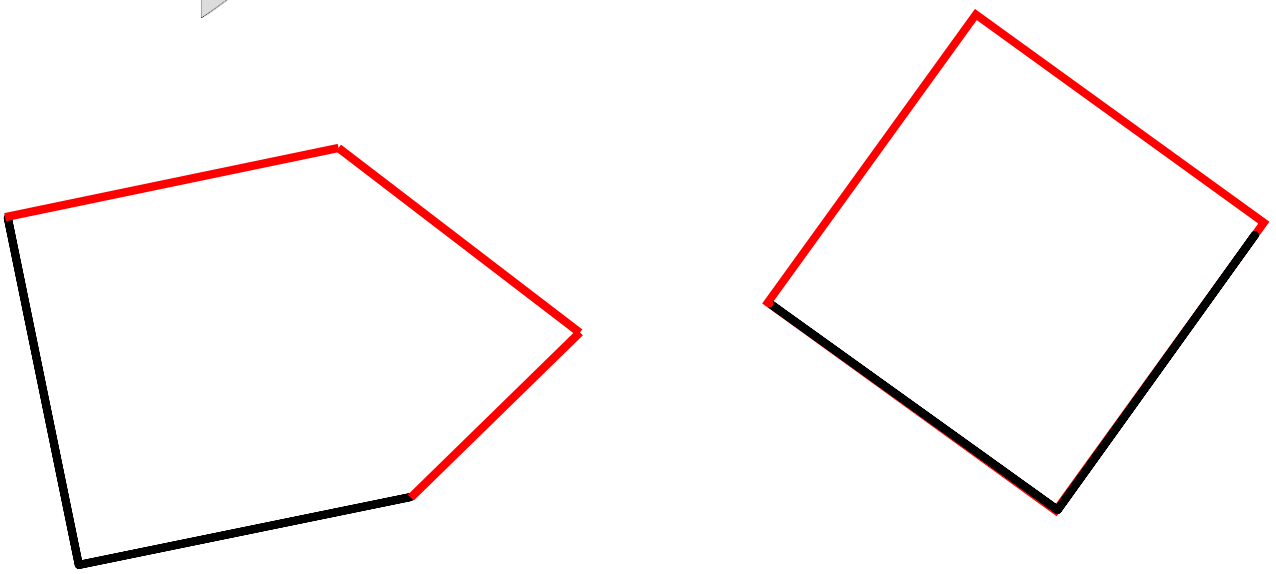

Consigne: Termine les polygones en respectant le nombres d'angles droits et de côtés demandés. Utilise ton équerre.

Je suis un polygone à 5 côtés et 2 angles droits.

Je suis un polygone à 4 côtés et 4 angles droits.